9/1/2026

Maths

1) Complete the number tracks.

a)

17	18	19							

b)

41	42	43							

c)

28	27	26							

d)

36	35	34							

1) Complete the sentences.

c)

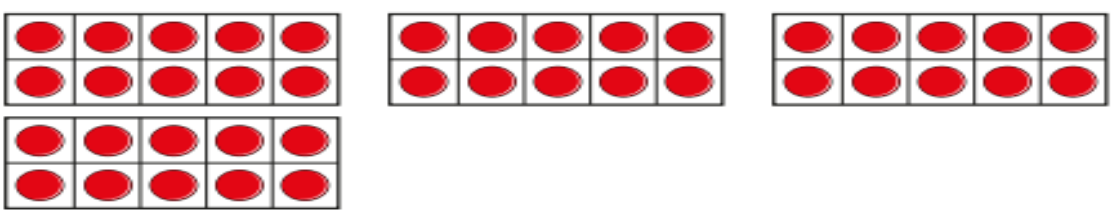

There are ☐ ones in 40

There are ☐ tens in 40

d)

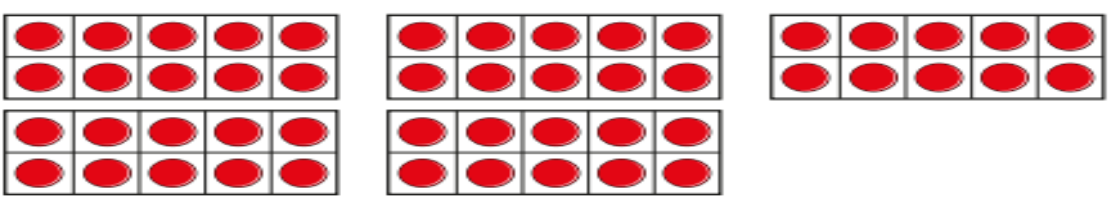

There are ☐ ones in 50

There are ☐ tens in 50